Assignment 3 Date: 22/12/20 Subject: Mathematics

Class:1 Teacher: Kalpana Bawa

Topic: Shapes and patterns

Q1:

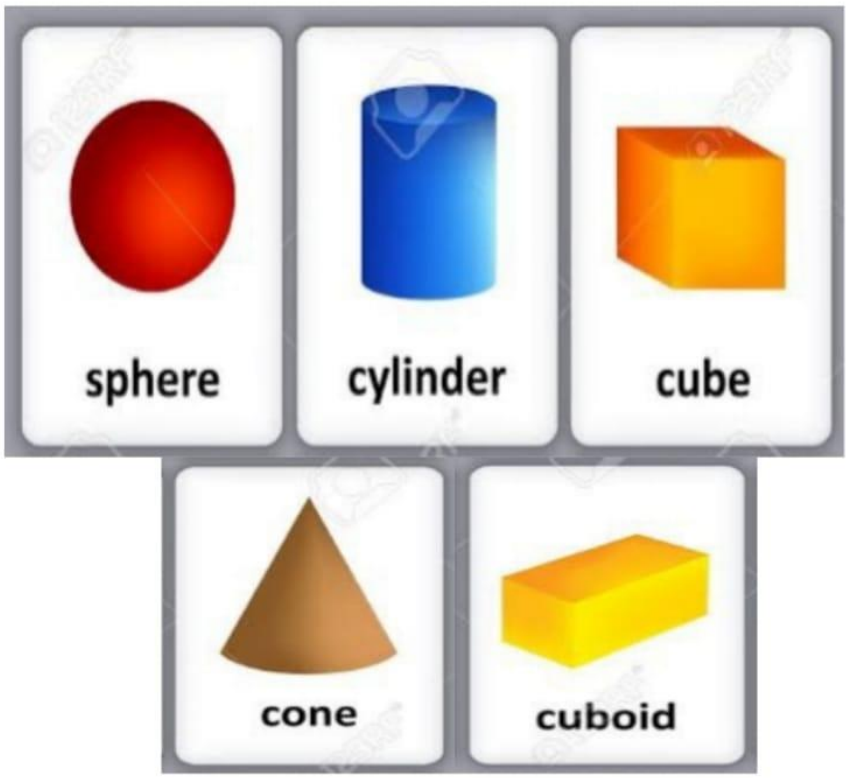

Name of the solid shapes (3d shapes)

Q2: match the following shapes with their names:

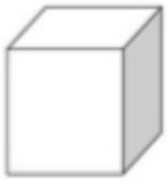	Sphere
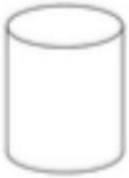	Cone
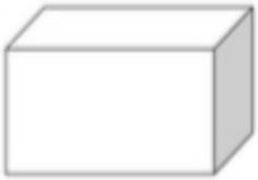	Cube
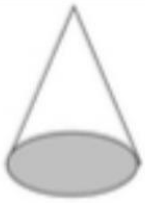	Cylinder
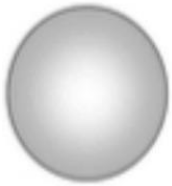	Cuboid

Q3:

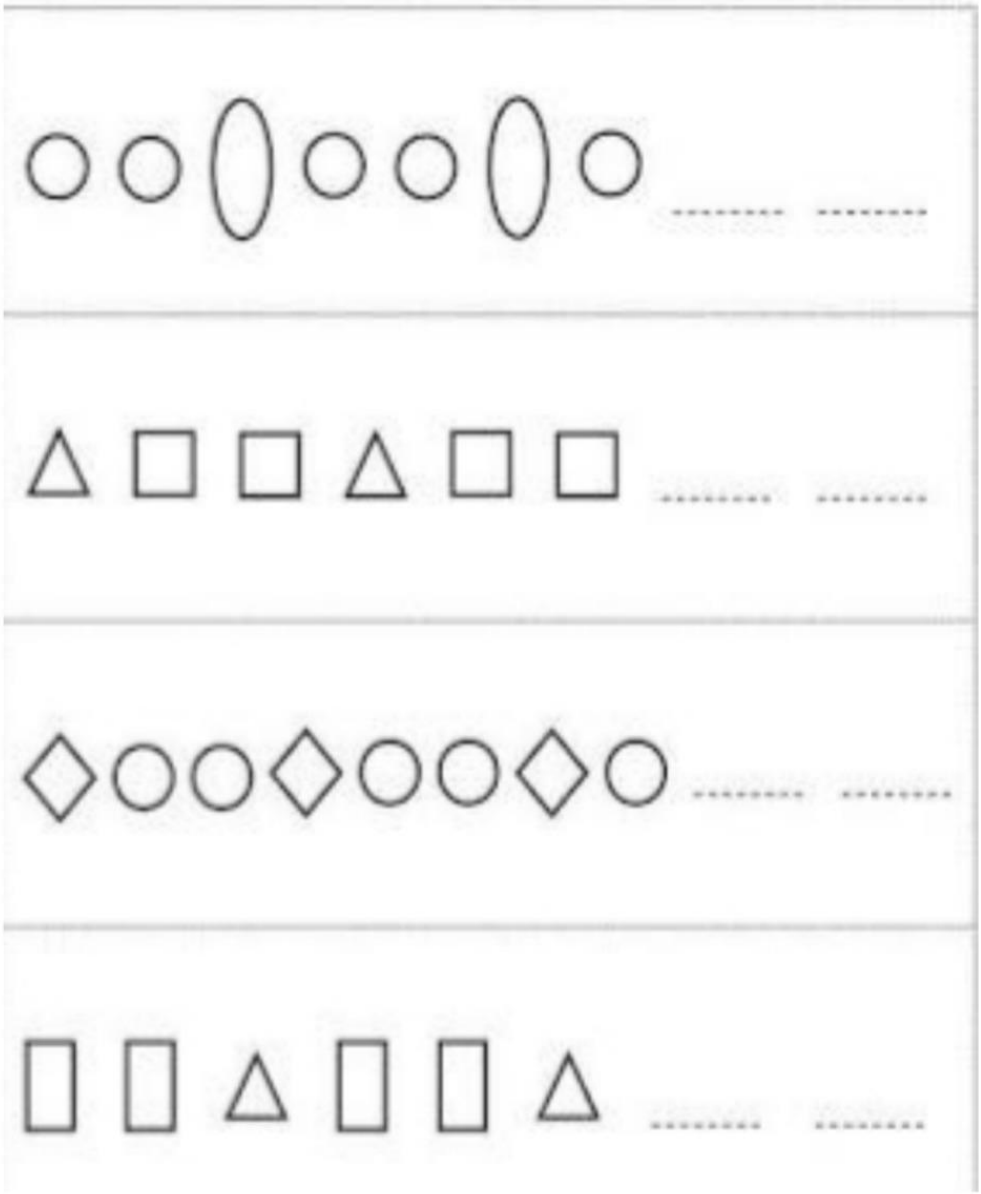

Continue the pattern by drawing the shapes that come next: